2025 national curriculum tests

Key stage 2

Mathematics braille transcript

Braille transcript for Paper 3: reasoning

Standards & Testing Agency

Transcription of the Braille Version

[braille page 1]

On your paper write:

Your first name
Your last name
Your date of birth
Your school name

Instructions

You must NOT use a calculator to answer any questions in this test.

You have 40 minutes to complete this test, plus your additional time allowance.

Follow the instructions for each question.

Work as quickly and as carefully as you can.

Some questions say: "Show your method." For these questions, you may get a mark for showing your method.

If you cannot do a question, go on to the next one. You can come back to it later, if you have time.

If you finish before the end, go back and check your work.

The questions are on different types of paper and diagrams are on opposite pages. Make sure you read everything carefully.

_____has been used in some questions to indicate a missing number.

:::::::::::

Test administration guidance

Note to test administrator
Please write the school DfE number on the pupil's braille script.

If you are acting as a scribe for a braillist, write the pupil's answers on a sheet of plain or lined paper and attach the braille diagrams showing the pupil's work.

[braille page 2]

1. Write the letters of the numbers that have 8 in the thousands place.
   P. 84 623
   Q. 28 436
   R. 683 052
   S. 8325
   T. 608 231

……

2. Write the letters of the numbers that are less than one million and fifty thousand.
   P. 1 400 000
   Q. 1 049 900
   R. 1 060 000
   S. 1 030 900

……

[braille page 3]

3. There were 15 961 people at a football game.
   Round 15 961 to the nearest hundred.

……

4. Jack buys 2 kilograms of pears.
   He spends £3.28
   What is the cost of one kilogram of pears?
   £____

……

Test administration guidance

There is no specific guidance for questions 1 – 4.

[braille page 4, facing page 5]

Diagram for Question 5

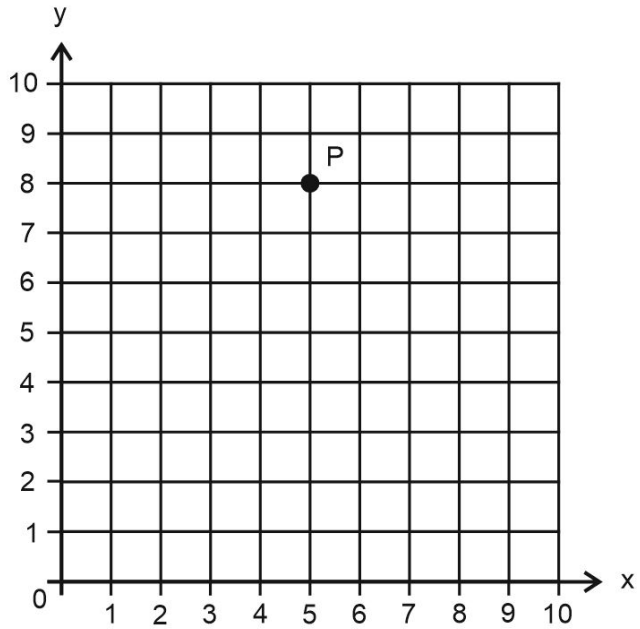

[braille page 5]

5. Look at the grid on the opposite page.
Point P is located at (5, 8) on the grid.
Point P is translated 4 units right, 6 units down and 2 units left.
What is the location of Point P after the three translations?
(____,____)

……

[braille page 6]

6. The mass of an empty truck is 2250 kilograms.
It is then loaded with 8 boxes.
The mass of each box is 25 kilograms.
What is the total mass of the truck and its load?
Show your method.
____ kilograms

……

Test administration guidance

5. Make sure the pupil finds the grid and point P on the facing page.

[braille page 7]

7. Look at the six mixed numbers below.
They are labelled P Q R S T and U.

P. $5\frac{2}{5}$

Q. $4\frac{2}{5}$

R. $6\frac{2}{4}$

S. $4\frac{2}{4}$

T. $7\frac{2}{4}$

U. $6\frac{2}{5}$

Write the letter of the mixed number from the list that is equivalent to each improper fraction below.

a) $\frac{26}{4}$

b) $\frac{27}{5}$

c) $\frac{30}{4}$

d) $\frac{32}{5}$

……

[braille page 8]

8. Ken buys three items.
The prices are shown below.
Milk: 80p
Cereal: £2.50
Bread: £1.15
He pays with a £20 note.
How much change does Ken get?
Show your method.
£____

……

Test administration guidance

7. Make sure the pupil finds the list of six mixed numbers.
   Encourage the pupil to write a before part a), b before part b), c before part c) and d before part d).

[braille page 9, facing page 10]

Diagram for Question 9

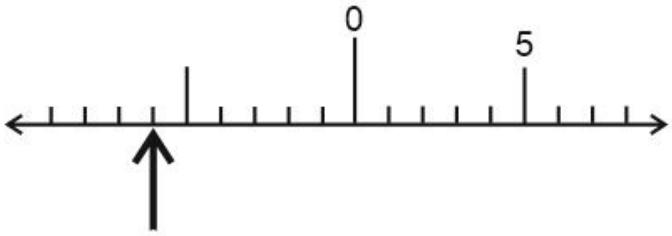

[braille page 10]

9. Look at the diagram on the opposite page.
It shows part of a number line with one arrow.
a) Write the number that the arrow is pointing to.
b) Write the number that is 16 less than 7

……

[braille page 11]

10. Here is some information about four animals in a zoo.

	Mass	Height
Elephant	6300 kg	3.4 m
Hippo	1100 kg	1.5 m
Rhino	2400 kg	1.7 m
Giraffe	1200 kg	6.0 m

,,,,,,,,,,,

Write the letters of the statements that are true.
P. The elephant is exactly three times heavier than the rhino.
Q. The hippo is a quarter of the height of the giraffe.
R. The rhino is 20 cm taller than the hippo.
S. The tallest animal is also the heaviest.

……

[braille page 12]

11. Write the letter of the number sentence that is correct.

P. $0.304 = \frac{4}{10} + \frac{3}{1000}$

Q. $0.43 = \frac{43}{1000}$

R. $0.403 = \frac{4}{10} + \frac{3}{1000}$

S. $0.034 = \frac{3}{10} + \frac{4}{1000}$

……

Test administration guidance

9. Make sure the pupil finds the diagram with the arrow under the line on the opposite page.
   Encourage the pupil to write a before part a) and b before part b).

[braille page 13]

12. Look at the six digital times below.
12:35
04:05
21:45
07:20
22:45
19:20
Write the digital time from the list that is equivalent to each written time below.
For example five past 4 in the morning is equivalent to 04:05
a) 25 minutes to 1 in the afternoon.
b) 20 minutes past 7 in the morning.
c) Quarter to 11 in the evening.

……

13. Write the four numbers below in order, starting with the least.

$\frac{9}{100}$ 0.999 $\frac{99}{100}$ 0.009

……

[braille page 14]

14. Look at this expression.
y + 4

a) Write the letter of the value for y that gives a prime number value for y + 4
P. y = 8
Q. y = 9
R. y = 10

b) Write the letter of the value for y that gives a square number value for y + 4
P. y = 5
Q. y = 6
R. y = 7

……

[braille page 15]

15. A factory makes T-shirts and dresses.
They pack them in boxes.
There are 50 T-shirts in a box.
a) How many T-shirts are there in 250 boxes?

There are 40 dresses in a box.
b) How many boxes are needed for 3000 dresses?

……

Test administration guidance

12. Encourage the pupil to braille a before part a) and b before part b) and c before part c).

14. Encourage the pupil to write a before part a) and b before part b).

15. Encourage the pupil to write a before part a) and b before part b).

[braille page 16, facing page 17]

Diagram for Question 16

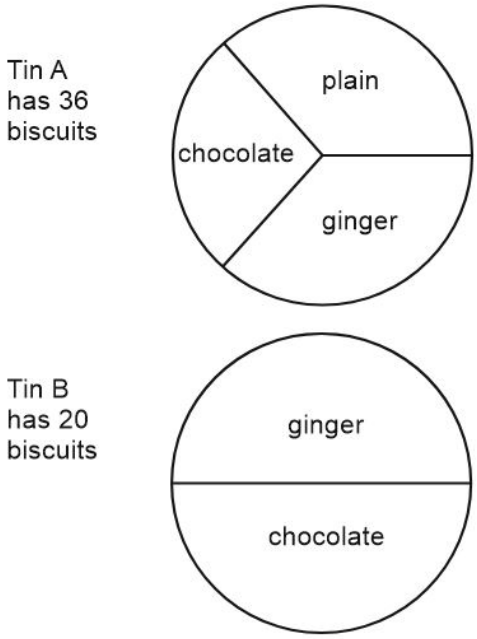

[braille page 17]

16. Look at the pie charts on the opposite page.
These pie charts show the biscuits in two tins.
Tin B has more chocolate biscuits than Tin A.
Explain why this is incorrect.

……

[braille page 18]

17. A shop buys 35 boxes of crisps.
Each box contains 48 packets of crisps.
On average, the shop sells 56 packets of crisps each day.
How many days will it take for all of the crisps to be sold?
Show your method.
____ days

……

18. a) Convert 5.65 km to metres.
____ m

b) Convert 35.5 cm to metres.
____ m

……

Test administration guidance

16. Make sure the pupil finds the two pie charts and the labels.

18. Encourage the pupil to write a before part a) and b before part b).

[braille page 19, facing page 20]

Diagram for Question 19

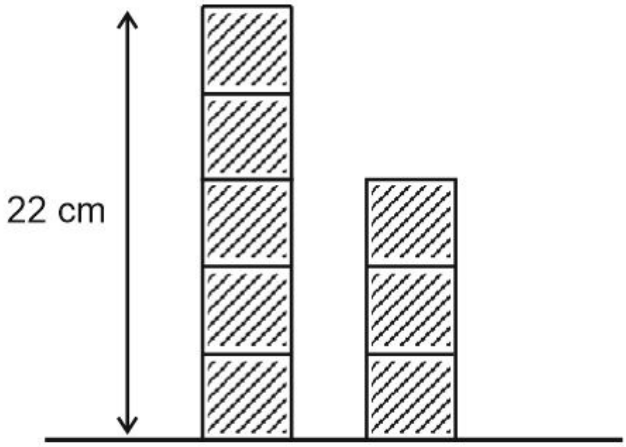

[braille page 20]

19. Look at the diagram on the opposite page.
Jacob has some wooden blocks that are all the same size.
He uses the blocks to make two towers.
One tower is 5 blocks tall.
The other tower is 3 blocks tall.
The height of the taller tower is 22 centimetres.
What is the height of the smaller tower?
Show your method.
____cm

……

[braille page 21, facing page 22]

Diagram for Question 20

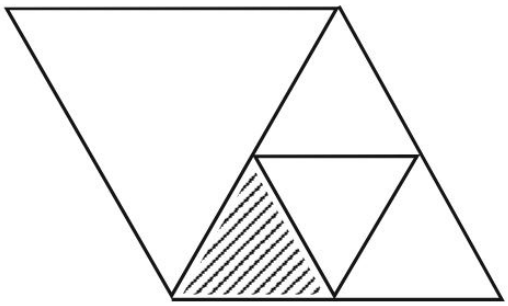

[braille page 22]

20. Look at the diagram on the opposite page.
It shows a shape made from two large equilateral triangles.
One of the large triangles is divided into four smaller equilateral triangles.
One of the small triangles is shaded.
What fraction of the whole shape is shaded?

……

Test administration guidance

19. Make sure the pupil finds the two towers in the diagram on the opposite page.

20. Make sure the pupil finds the larger and smaller equilateral triangles in the diagram on the opposite page.

[braille page 23]

21. Here is some information about a number:
It has two digits.
It is a multiple of 7
One of the digits is 8
Write all the possible numbers that the number could be.

…….....……

[braille page 24, facing page 25]

Diagram for Question 22

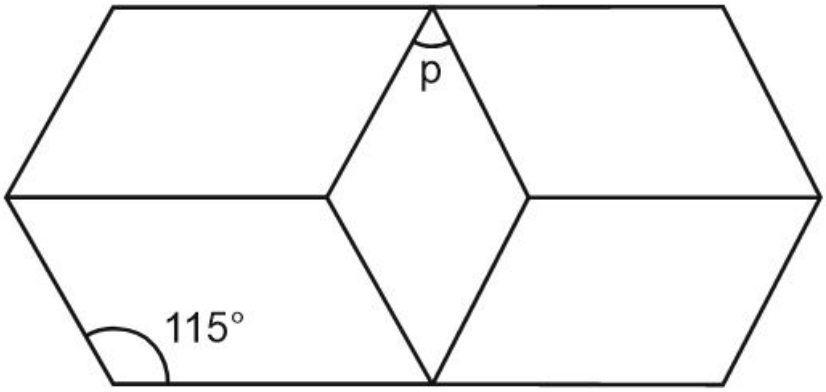

[braille page 25]

22. The diagram on the opposite page shows four identical parallelograms and a rhombus.
One angle is labelled 115°.
Another angle is labelled p.
Calculate the size of angle p.
Show your method.
____°

::::::::::::

END OF TEST

Test administration guidance

22. Make sure the pupil finds the five shapes and the two labelled angles in the diagram on the opposite page.

[BLANK PAGE]

This page is intentionally blank.

[BLANK PAGE]

This page is intentionally blank.

Standards & Testing Agency

Key stage 2 mathematics
Braille transcript for Paper 3: reasoning

Print version product code: STA/25/8919/BTp ISBN: 978-1-83507-331-5
Electronic PDF version product code: STA/25/8919/BTe ISBN: 978-1-83507-343-8

For more copies
Additional copies of this braille print test paper can be ordered by contacting the national curriculum helpline on 0300 303 3013. After the test window, a transcript can be downloaded from www.gov.uk/government/collections/national-curriculum-assessments-past-test-materials.

© Crown copyright

The materials in this booklet are Crown copyright. You may re-use them (not including logos) free of charge in any format or medium in accordance with the terms of the Open Government Licence v3.0, which can be found on the National Archives website and accessed via the following link: www.nationalarchives.gov.uk/doc/open-government-licence.

If you have any queries regarding these test materials, contact the national curriculum assessments helpline on 0300 303 3013 or email assessments@education.gov.uk.